Theory Crossover Information

The Keyboard Harmony crossover period will be in effect through **June 2018**.

During the crossover period, two separate Keyboard Harmony examination papers will be offered for each level: one based on the *Theory Syllabus, 2009 Edition* and the other on the *Theory Syllabus, 2016 Edition*. Upon arriving at their examination, each student will be given the appropriate paper to match their preparation. **Students are responsible for knowing which syllabus they have used for preparation.**

The following is an example of a Level 10 Keyboard Harmony examination based on the *Theory Syllabus, 2016 Edition* requirements.

Additional examples based on the *Theory Syllabus, 2016 Edition* requirements will be provided in the *Official Examination Papers, 2017 Edition* booklets, available for purchase in August 2017.

For examples of Keyboard Harmony examinations based on the *Theory Syllabus, 2009 Edition* requirements, consult the *Official Examination Papers, 2015 Edition.*

© Copyright 2017 The Royal Conservatory of Music

Level 10 Keyboard Harmony

Practice Paper 1

The Royal Conservatory®
The finest instrument is the mind.

Total Marks

Student's Name: _____

Confirmation Number

Maximum Marks

10 **1.** Improvise a four-measure consequent (answer) to *each* of the two given antecedent (question) phrases. One answer should demonstrate a parallel period while the other should demonstrate a contrasting period. Both consequents should modulate to an appropriate goal key. Add a bass line to the given phrase and bass notes at the cadences.

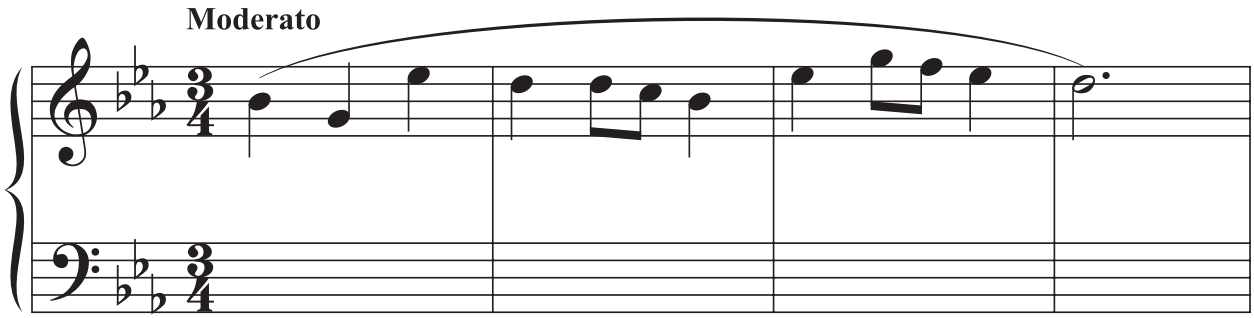

Examiner's Comments: _____

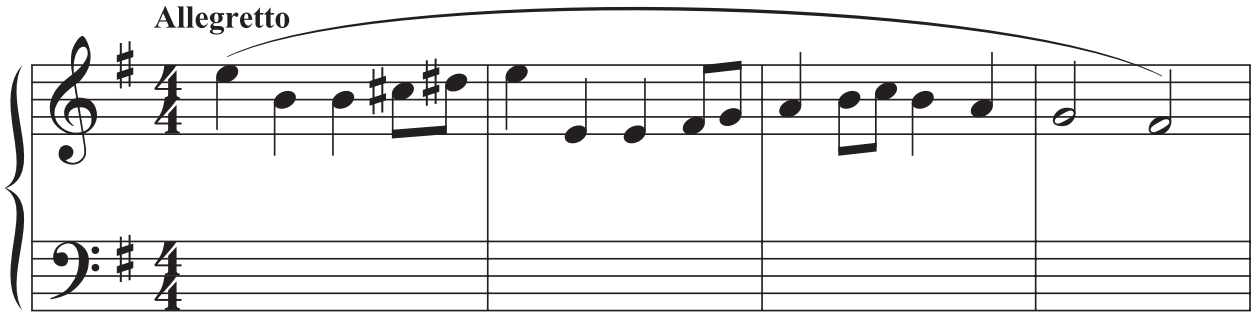

Examiner's Comments: _____

© Copyright 2017 The Royal Conservatory of Music

5 **2.** Play a sequence of descending fifths using diatonic 7th chords in the key specified by the examiner (major and minor keys up to *three* sharps or flats).

Examiner's Comments: _____

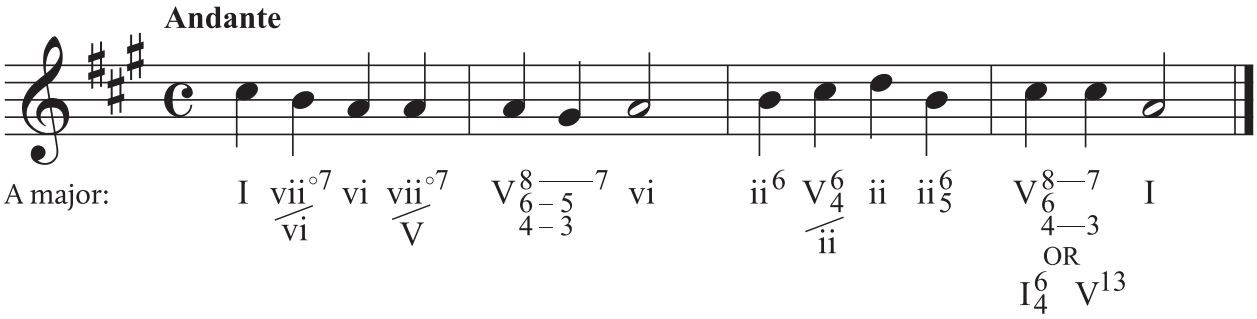

15 **3.** Play the following chord progression in keyboard style using the given melody.

Examiner's Comments: _____

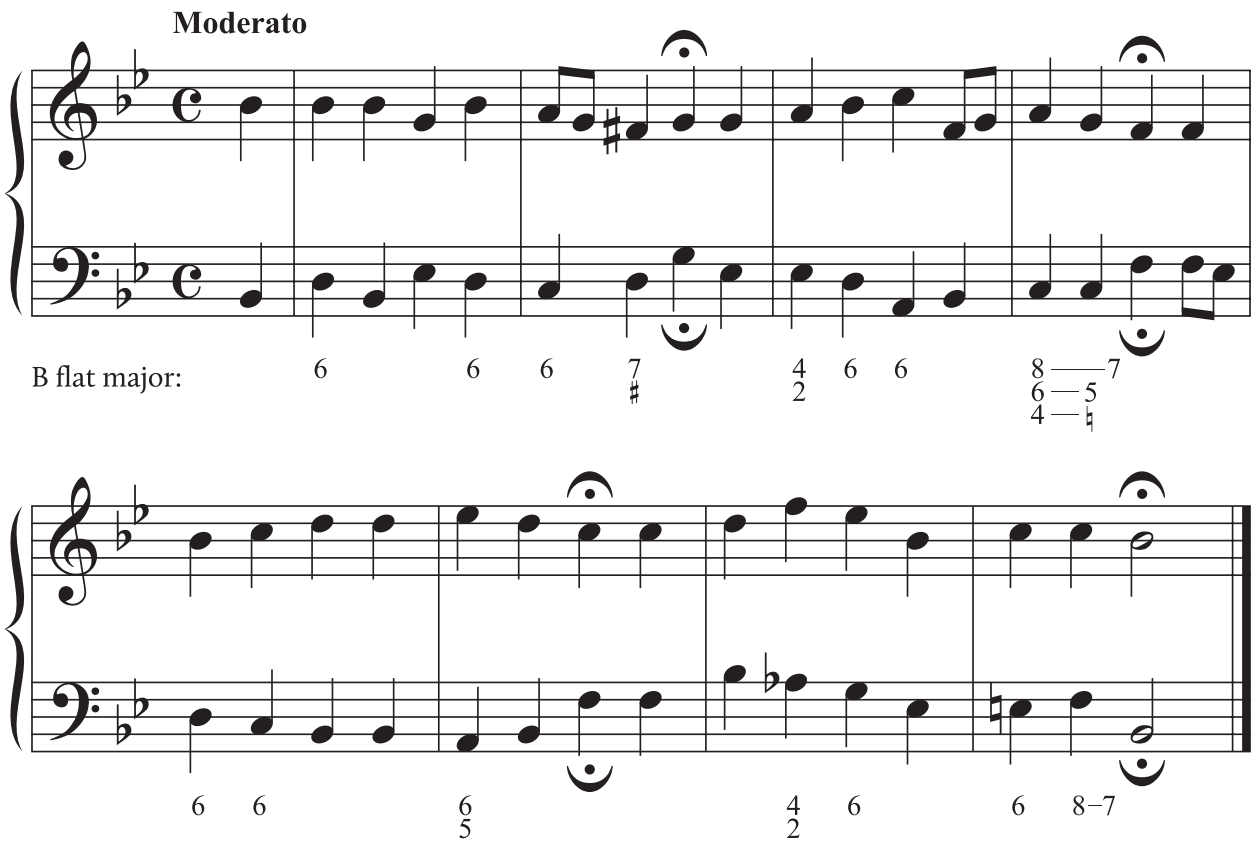

25 **4.** Add alto and tenor parts in keyboard style to the given soprano and bass. Follow the given figured bass symbols.

Examiner's Comments: _____

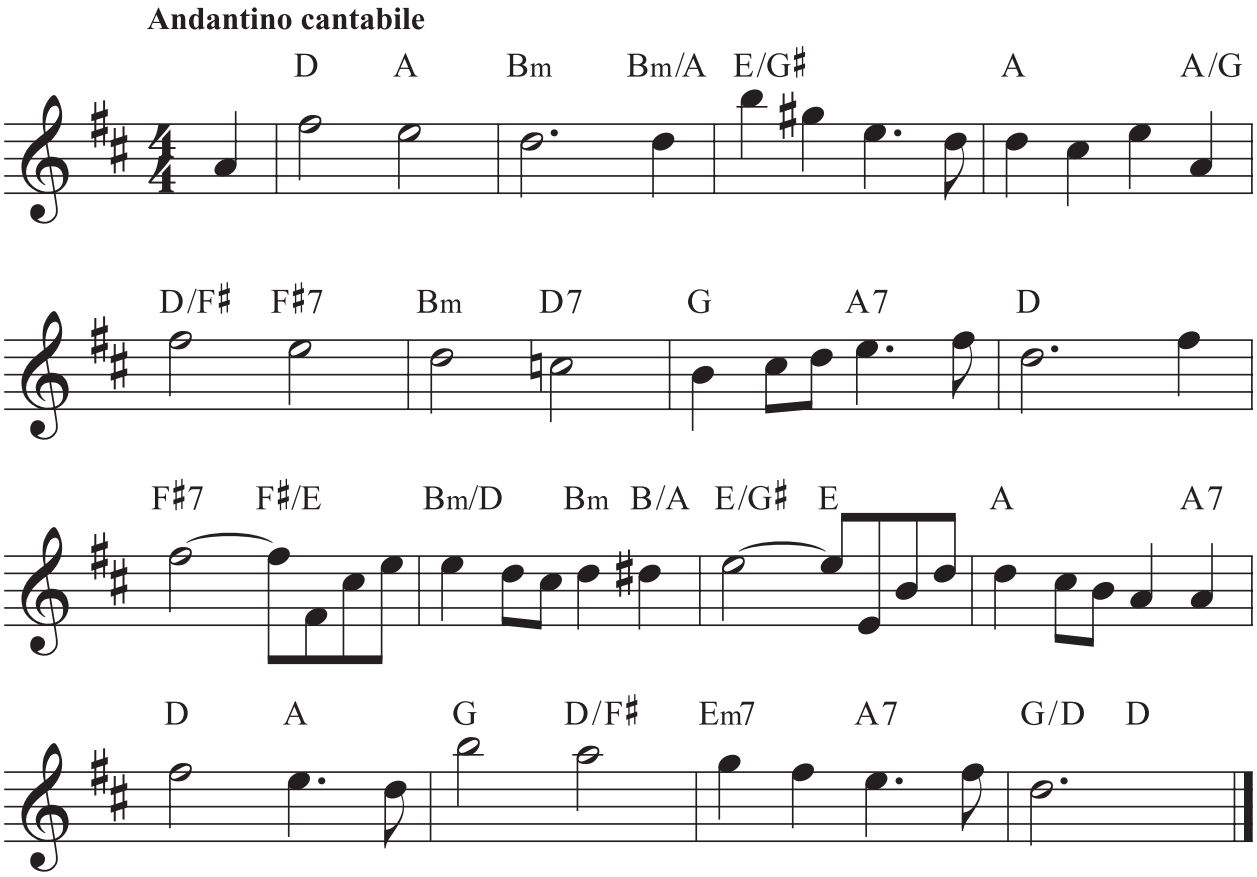

20 **5.** Create an accompaniment for the following melody, observing the given *root/quality chord symbols*.

Examiner's Comments: _____

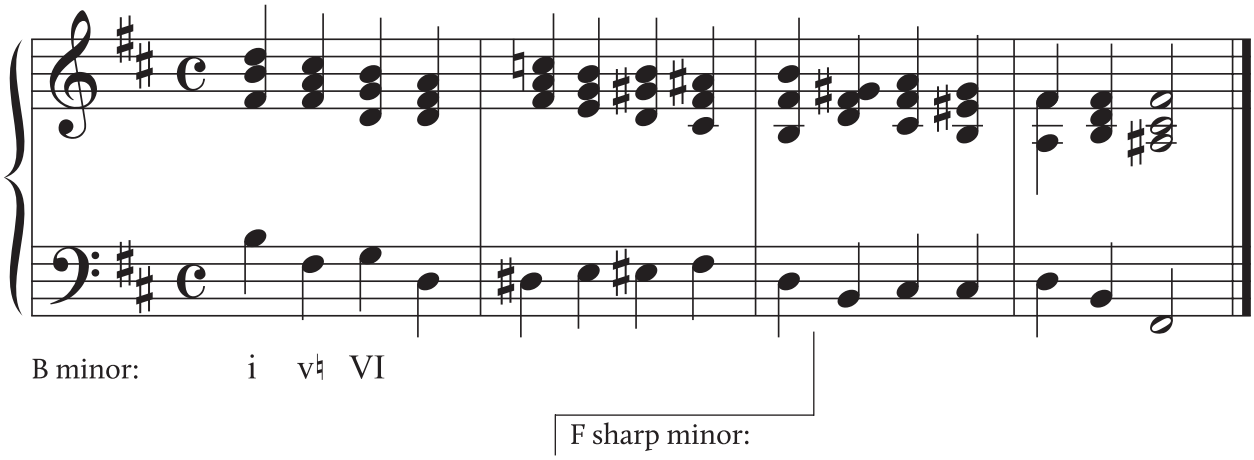

10 **6. a.** The following passage begins in B minor and modulates to F sharp minor. Play the passage, indicating the *functional chord symbol* for each chord after you play it.

b. Name the type of sequence used in measure 1.

Examiner's Comments: _____

15 **7.** The following movement by Cornelius Gurlitt is in sonata form.

a. Analyze the movement by indicating the measure numbers for the following elements.

i. Primary key

ii. Exposition. In the exposition, indicate:
- theme 1
- bridge (transition)
- theme 2
- *codetta* (close)

iii. Development. In the development, indicate:
- dominant preparation

iv. Recapitulation. In the recapitulation, indicate:
- theme 1
- bridge (transition)
- theme 2
- *codetta* (close)

b. Name the key at each of the following measures.
- measure 1 (primary key)
- measure 23
- measure 47
- measure 49
- measure 62
- measure 84

c. Identify the source of the material in each of the following passages by giving the measure numbers at which it first occurred.
- measure 47 to measure 54 (downbeat)
- measure 54 to measure 61

Examiner's Comments: _____

CONTINUED NEXT PAGE

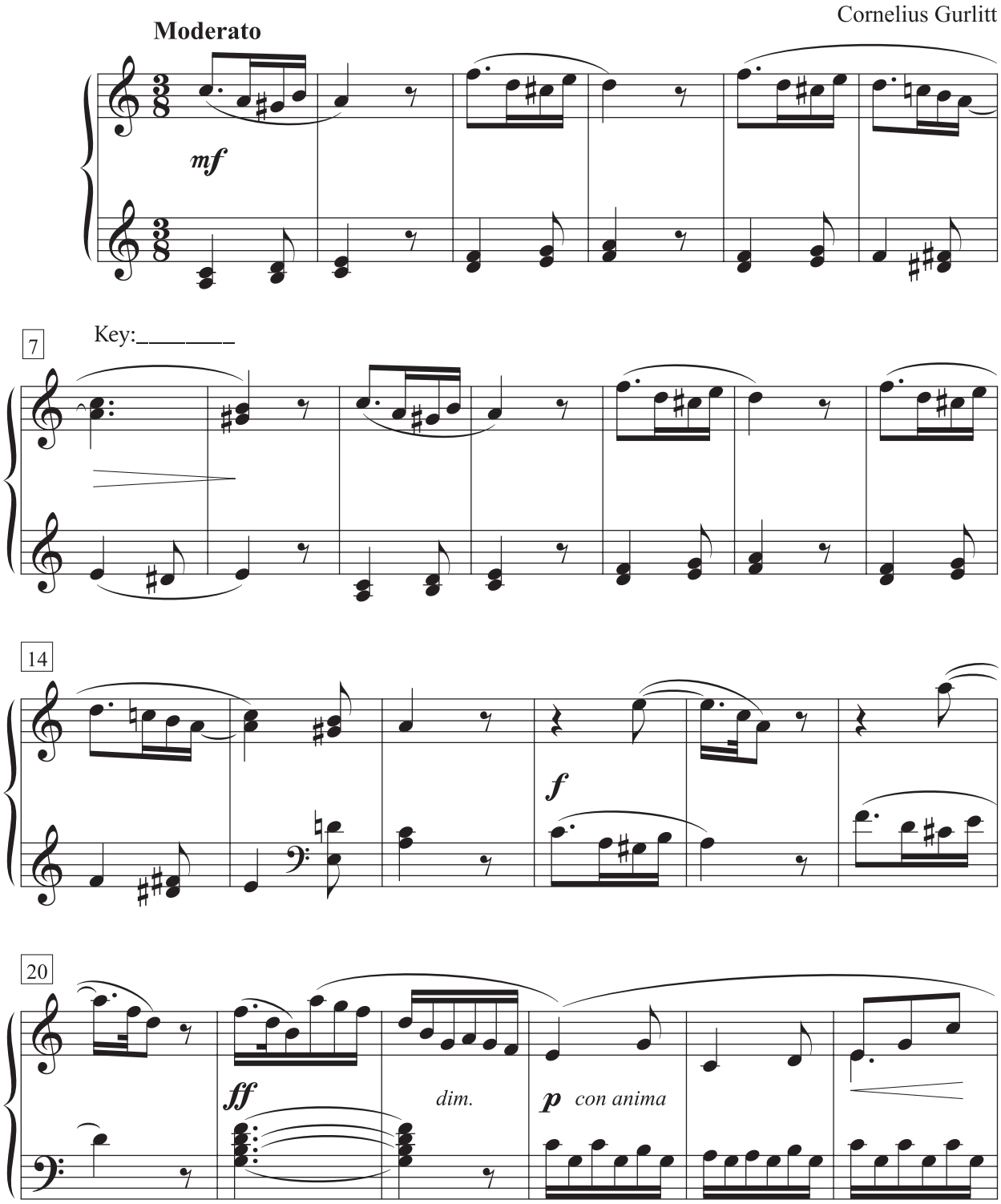

CONTINUED NEXT PAGE

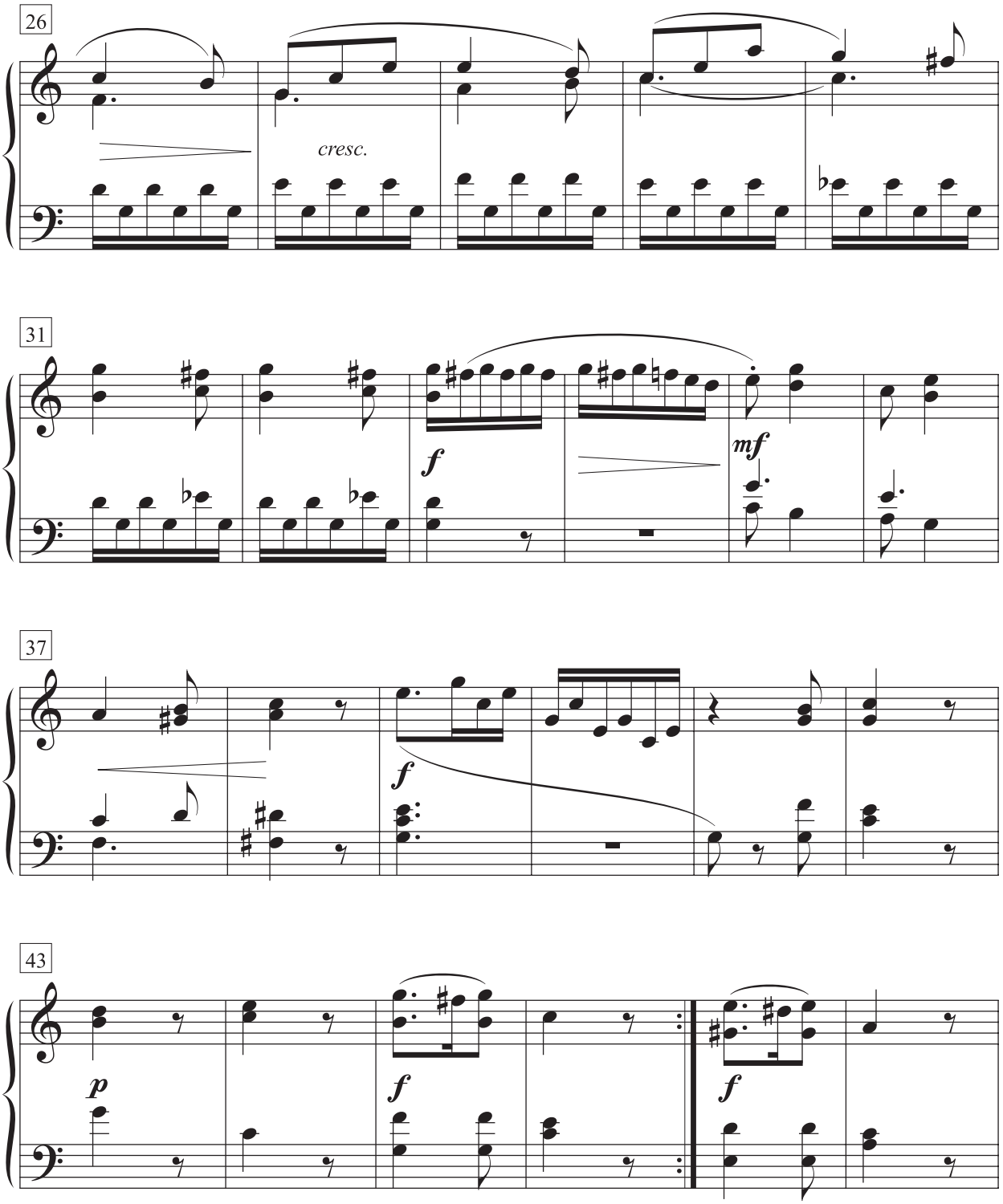

CONTINUED NEXT PAGE

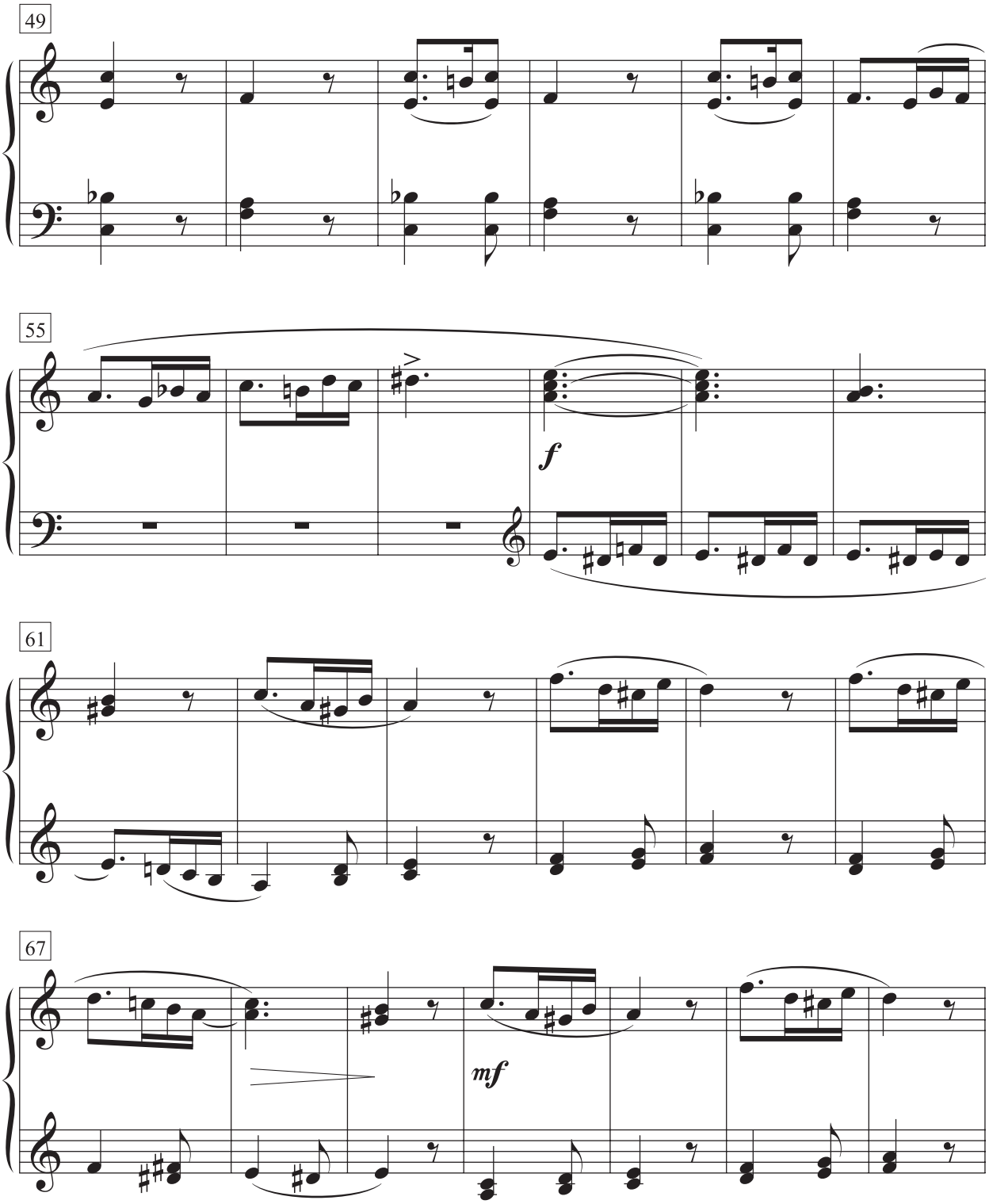

CONTINUED NEXT PAGE

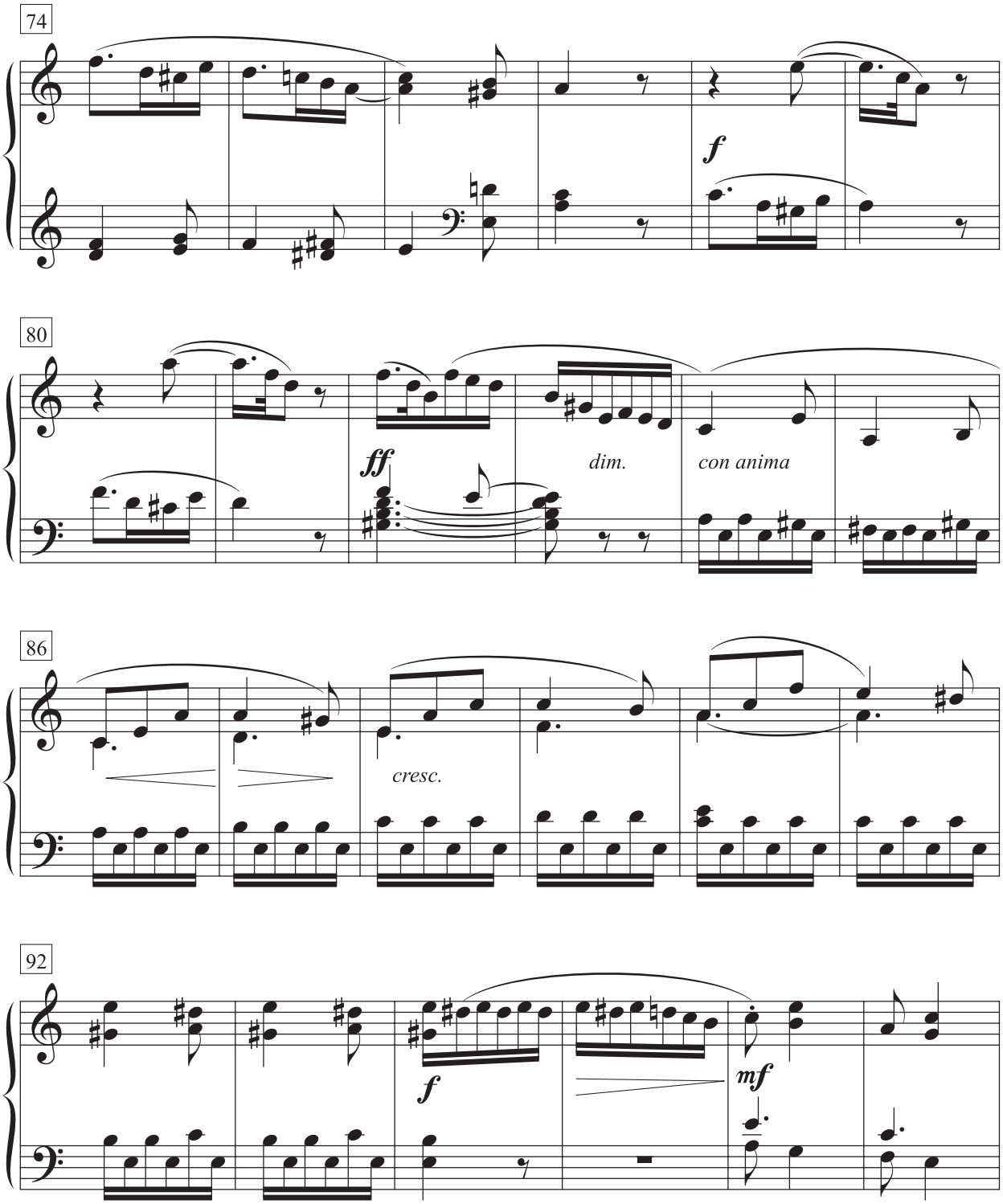

CONTINUED NEXT PAGE

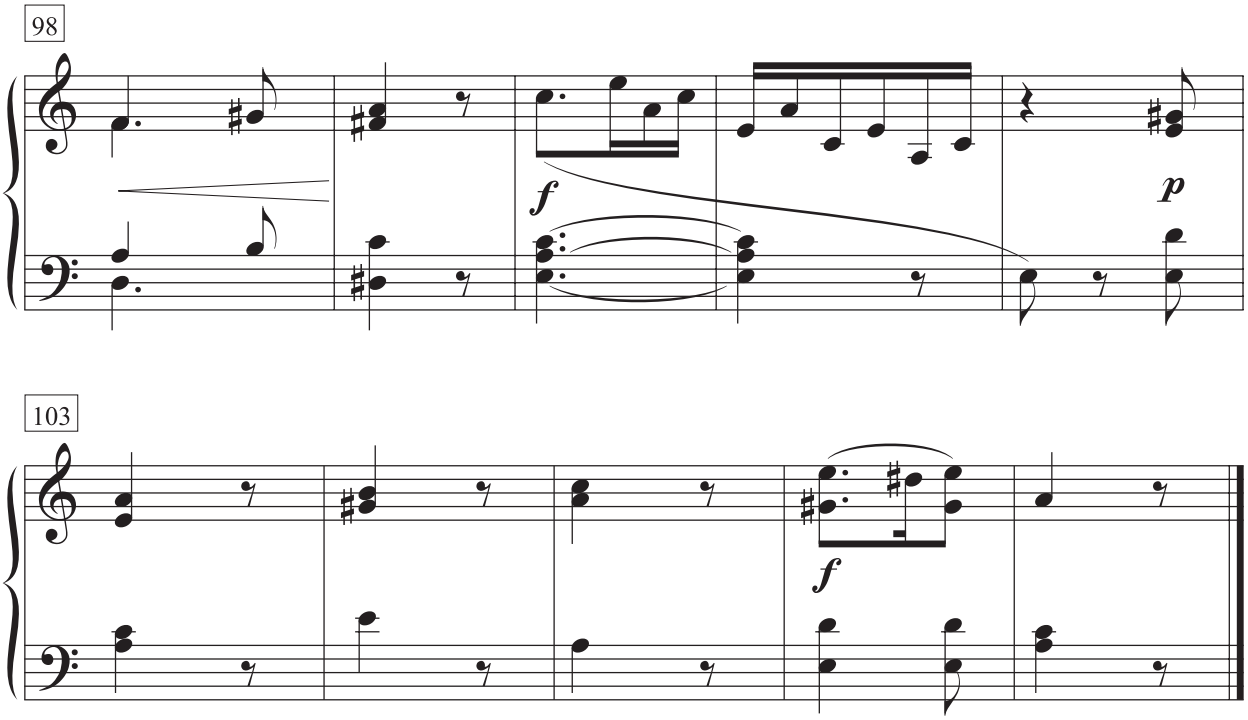
98
f
p
103
f